Determine the acceleration and the tension (when it exists) in the following cases:	
1	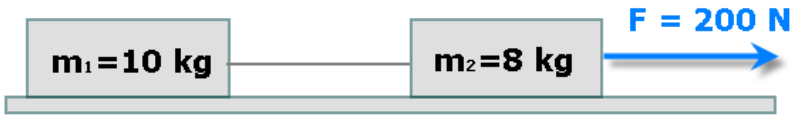 μ = 0.2
2	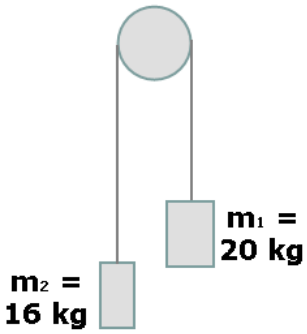
3	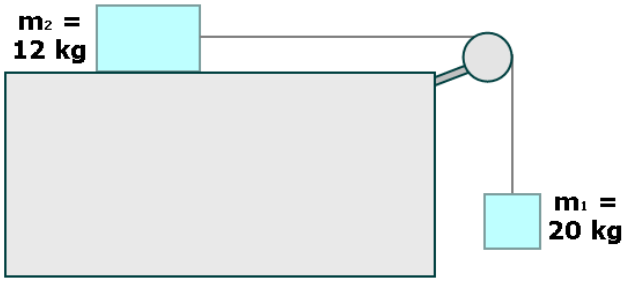 μ = 0.1
4	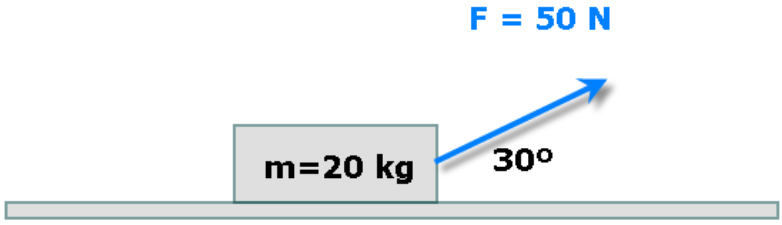 μ = 0.25
5	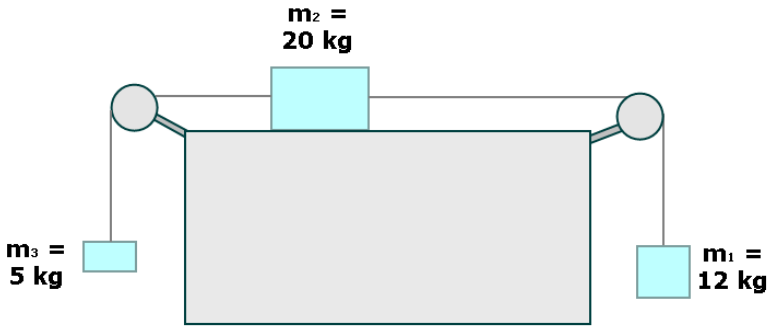 μ = 0.2