Rafa Muñoa
Lizardi Institutua
Zarautz

Covalent Bonding: solutions

EXERCISE: Draw the following molecules, using the Lewis notation	
NH_3	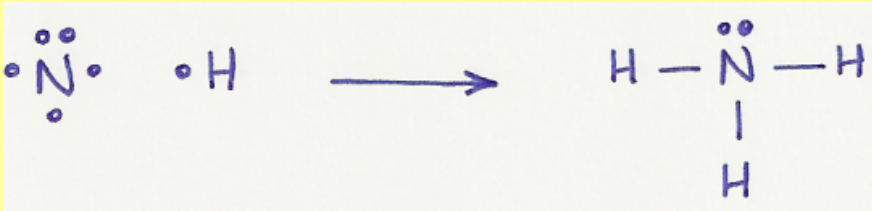
CO_2	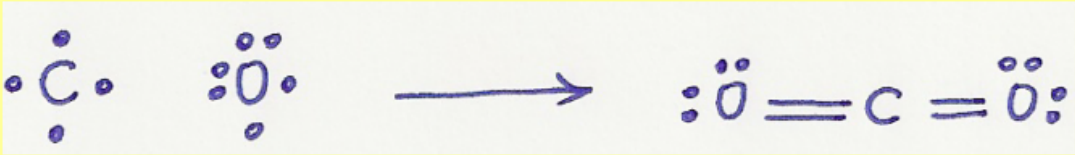
CH_4	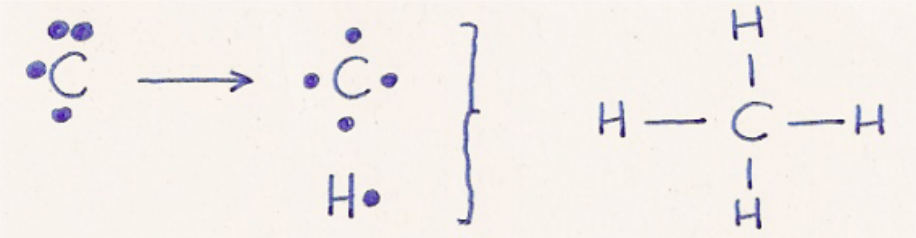
H_2S	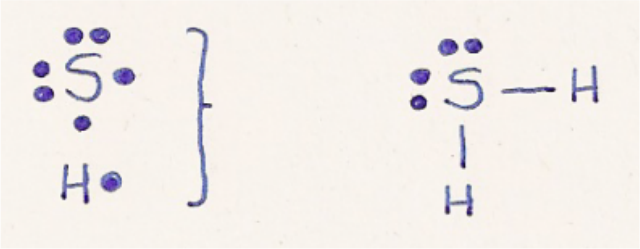

Rafa Muñoa
Lizardi Institutua
Zarautz

Covalent Bonding: solutions

CO	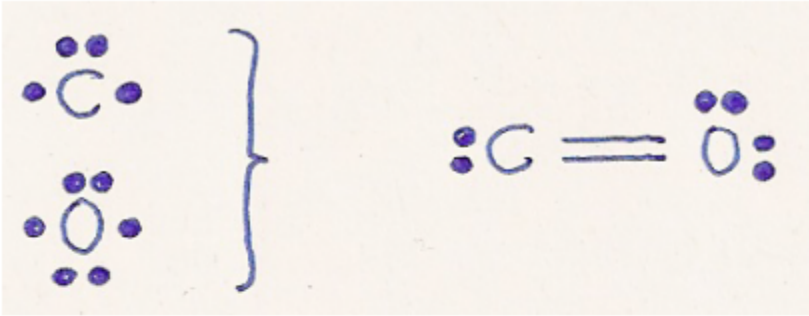
BF_3	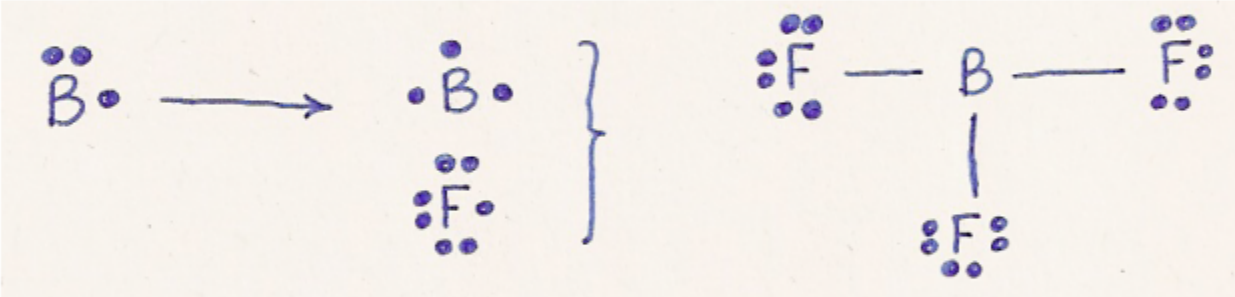
HCl	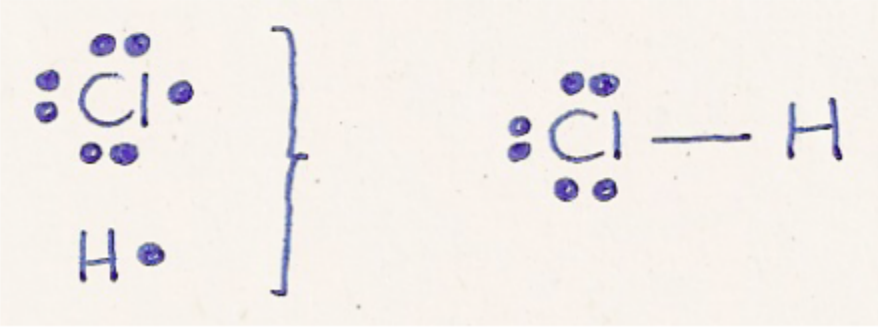

Rafa Muñoa
Lizardi Institutua
Zarautz

Covalent Bonding: solutions

SO_2	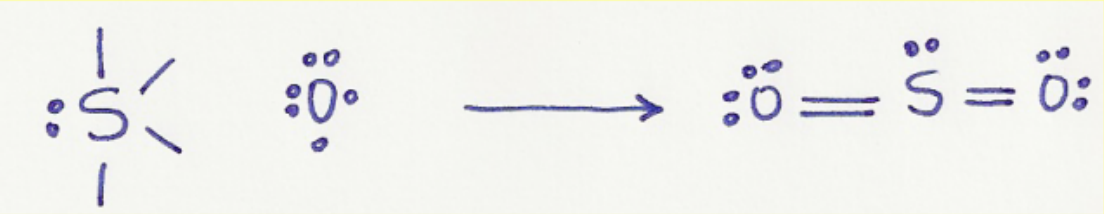
SO_3	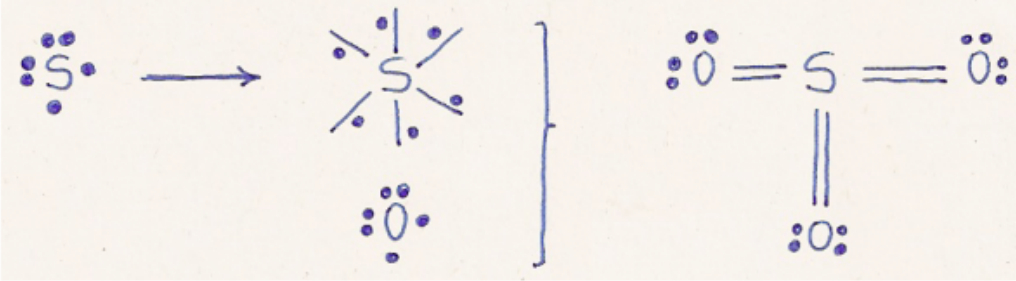
PCl_3	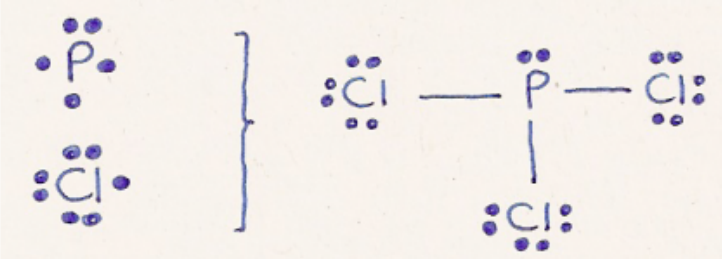
PCl_5	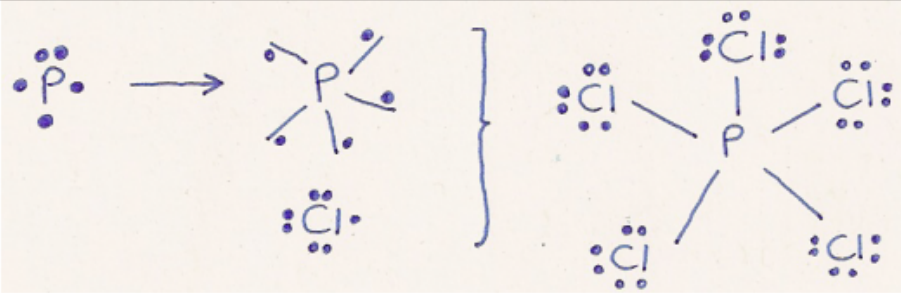

Rafa Muñoa
Lizardi Institutua
Zarautz

Covalent Bonding: solutions

SF_6	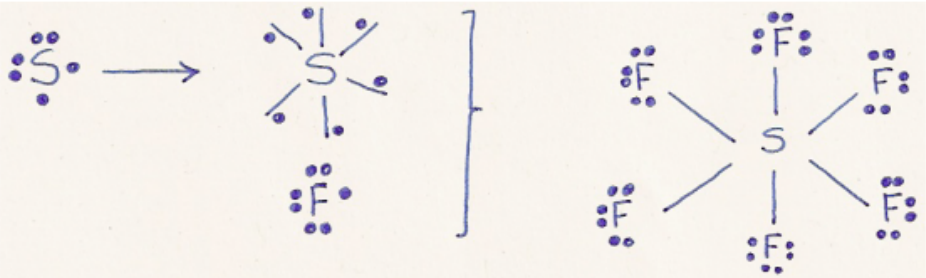
HCN	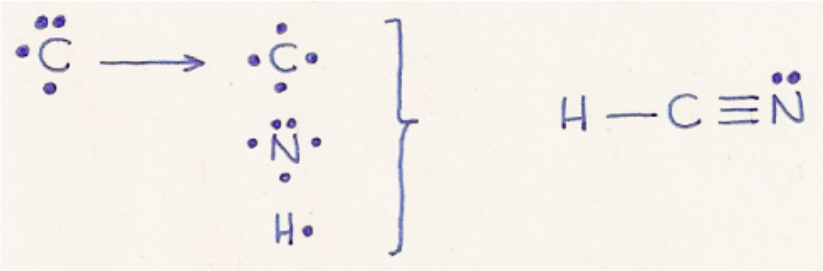
P_2O_5	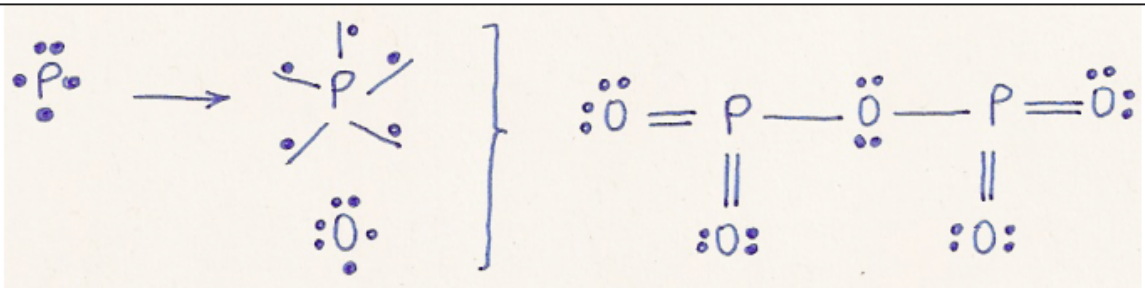
Cl_2O_5	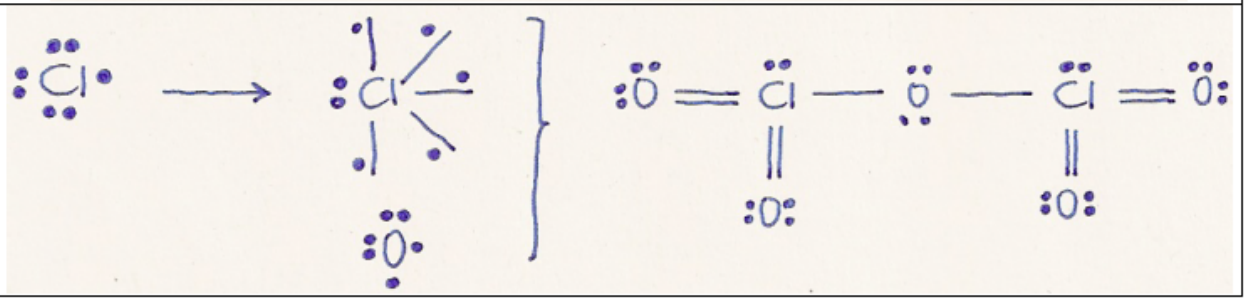